Ash Plumes

Overview:

Composite volcanoes usually erupt with large clouds of ash, called "ash plumes." Volcanologists track ash plumes and relay the information to air traffic controllers so that airplanes do not fly through them. Engines can become clogged if an airplane flies through an ash plume. During this activity students will use satellite images to track the movement of an ash plume from Mt. Spurr in Alaska.

Objectives:

The student will:

- measure the length of an ash plume on a satellite image;
- calculate the length of an ash plume by using a ruler and the scale on a satellite image;
- graph the growth of an ash plume; and
- use graphed information to predict the length of an ash plume 260 minutes after eruption.

National Standards:

Unifying Concepts and Processes
[5-8] Change, constancy & measurement

Science as Inquiry
[5-8] Understanding of scientific concepts; Abilities necessary to do scientific inquiry

Earth & Space Science Standards
[5-8] Structure of Earth system
[5-8] Earth's history

Alaska Grade Level Expectations Addressed:

Science
[7] SA1.1 The student demonstrates an understanding of the processes of science by asking questions, predicting, observing, describing, measuring, classifying, making generalizations, inferring, and communicating
[7] SD2.2 The student demonstrates an understanding of the forces that shape Earth by describing how the movement of the tectonic plates results in both slow changes (e.g., formation of mountains, ocean floors, and basins) and short-term events (e.g., volcanic eruptions, seismic waves, and earthquakes) on the surface

©2001, 2007 UAF Geophysical Institute

Ash Plumes

Materials:

- Rulers (metric—one per student)
- Calculators
- Student Information Sheet: “Ash Plume 1”
- Student Information Sheet: “Ash Plume 2”
- Student Information Sheet: “Ash Plume 3”
- Student Information Sheet: “Ash Plume 4”
- Student Worksheet: “Measuring Ash Plumes”
- Student Worksheet: “Graphing Ash Plumes”

Answers to Student Worksheet:

Measuring Ash Plumes:

1.

Satellite Image	Minutes Since Eruption	Plume Length in centimeters (cm)	Actual Plume Length in kilometers (km)
#1	40	3	75
#2	170	11	275
#3	200	12	300

2. Acceptable answers: any number from 340 - 360 km
3. True

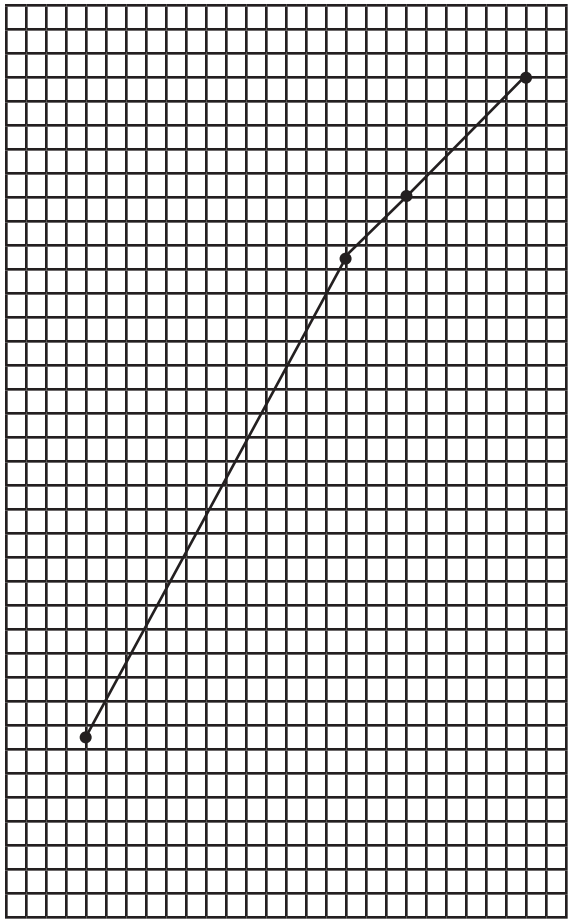

Graphing Ash Plumes:

©2001, 2007 UAF Geophysical Institute

Ash Plumes

Activity Procedure:

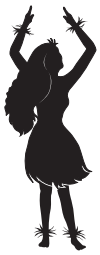

Cultural Tie

The wind carries ash around the world. Ask students to interview Hawaiian language experts to learn local words for the winds.

1. Shield volcanoes, such as those in Hawai‘i, rarely produce ash plumes, however, composite volcanoes, such as those found in Alaska, produce large plumes. Explain that the wind can carry volcanic ash far from a volcano’s vent. Scientists track ash plumes to warn pilots of plume locations because airplanes can be disabled if they fly through an ash plume. Volcanic smog, a common hazard in Hawai‘i, also is transported by the wind, though not as far as airborne ash.
2. Explain that students will track the movement of an ash plume from Mt. Spurr volcano in Alaska using satellite images. Distribute rulers, calculators, Student Information Sheets: “Ash Plume 1,” “Ash Plume 2,” “Ash Plume 3” and “Ash Plume 4,” and Student Worksheets: “Measuring Ash Plumes” and “Graphing Ash Plumes” to each student. Students can work in pairs to share the Student Information Sheets.
3. Ask students to arrange their satellite images in the proper time sequence.
4. Ask students to look at the chart on the Student Worksheet: “Measuring Ash Plumes.” Point out that the first blank column on the chart reads “Minutes Since Eruption.” Ask students to locate the amount of time that has passed since the eruption on the bottom of each image, then record this information on the chart.
5. Ask students to look at the column “Plume Length in Centimeters.” Using a ruler, demonstrate how to measure the ash plume from one end to the other at its longest point (end to end). Round the measurement to the nearest centimeter. Ask students to write the results of their measurements for each image in the appropriate chart box.
6. Ask students to look at the column “Actual Plume Length in Kilometers.” Using the scale on one of the satellite images, demonstrate that four centimeters represent 100 kilometers. Write the following on the board: 4 cm = 100 km
7. To find how many kilometers are represented by one centimeter, use the following equation: 100 km ÷ 4 cm = 25 km/cm. Therefore, to find the actual plume length, ask students to multiply the plume length in centimeters by 25 km/cm.

   Plume length in cm X 25 km/cm = Plume length in km

8. Ask students to perform the calculation for each ash plume and write their answers in appropriate chart boxes.
9. After all students have completed their charts ask them to look at the Student Worksheet: “Graphing Ash Plumes.” Demonstrate how students can use the information in their chart to plot the growth of Mt. Spurr’s ash plume over time.
10. Ask students to extend the line on their graphs to 260 minutes to estimate the length of the ash plume at that time. Point out that Ash Plume #4 goes off the image, so they are unable to measure it. Student estimates should be between 340 and 360 km.

©2001, 2007 UAF Geophysical Institute

Ash Plume 1

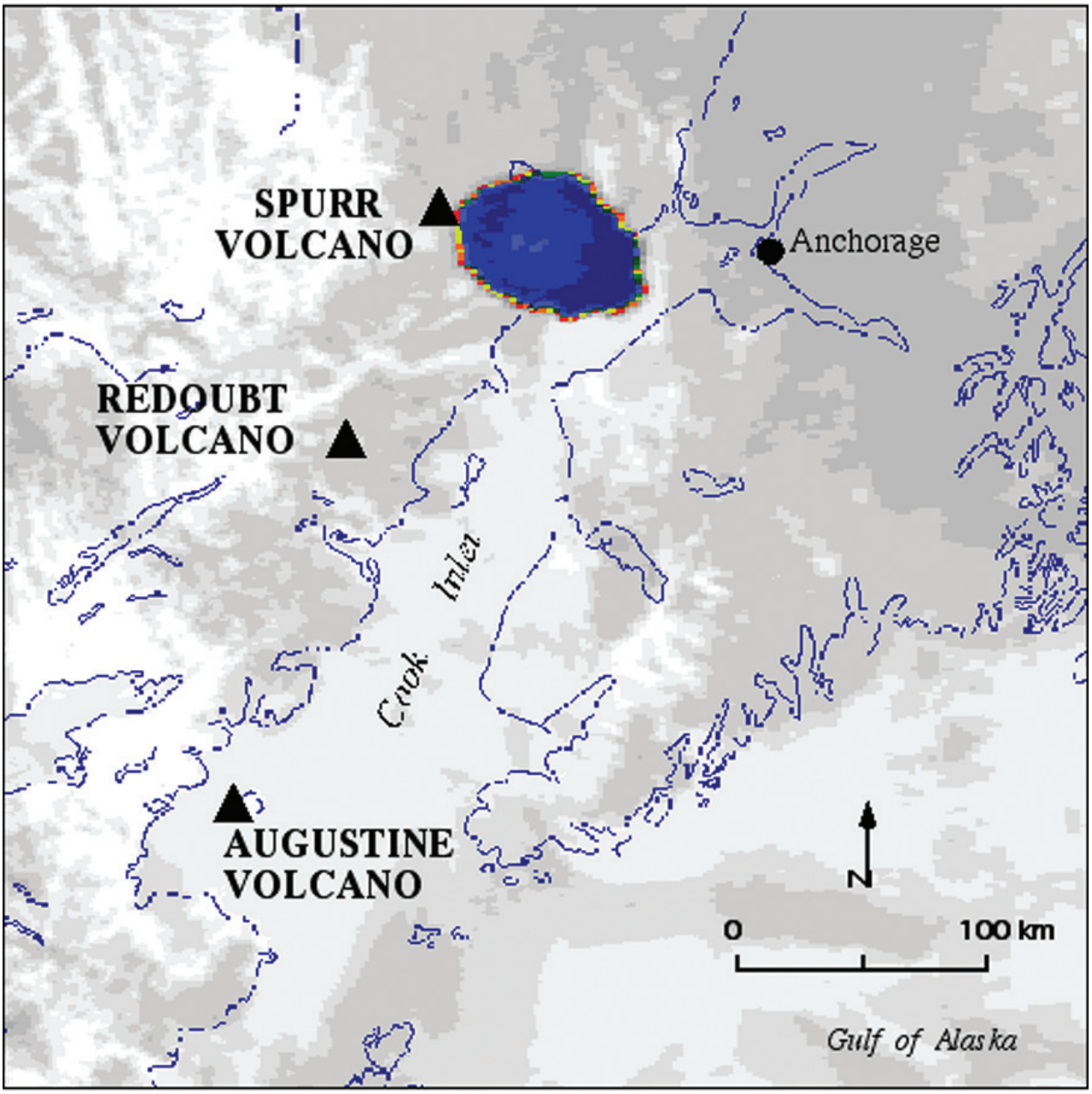

40 Minutes After Eruption

©2001, 2007 UAF Geophysical Institute

Ash Plume 2

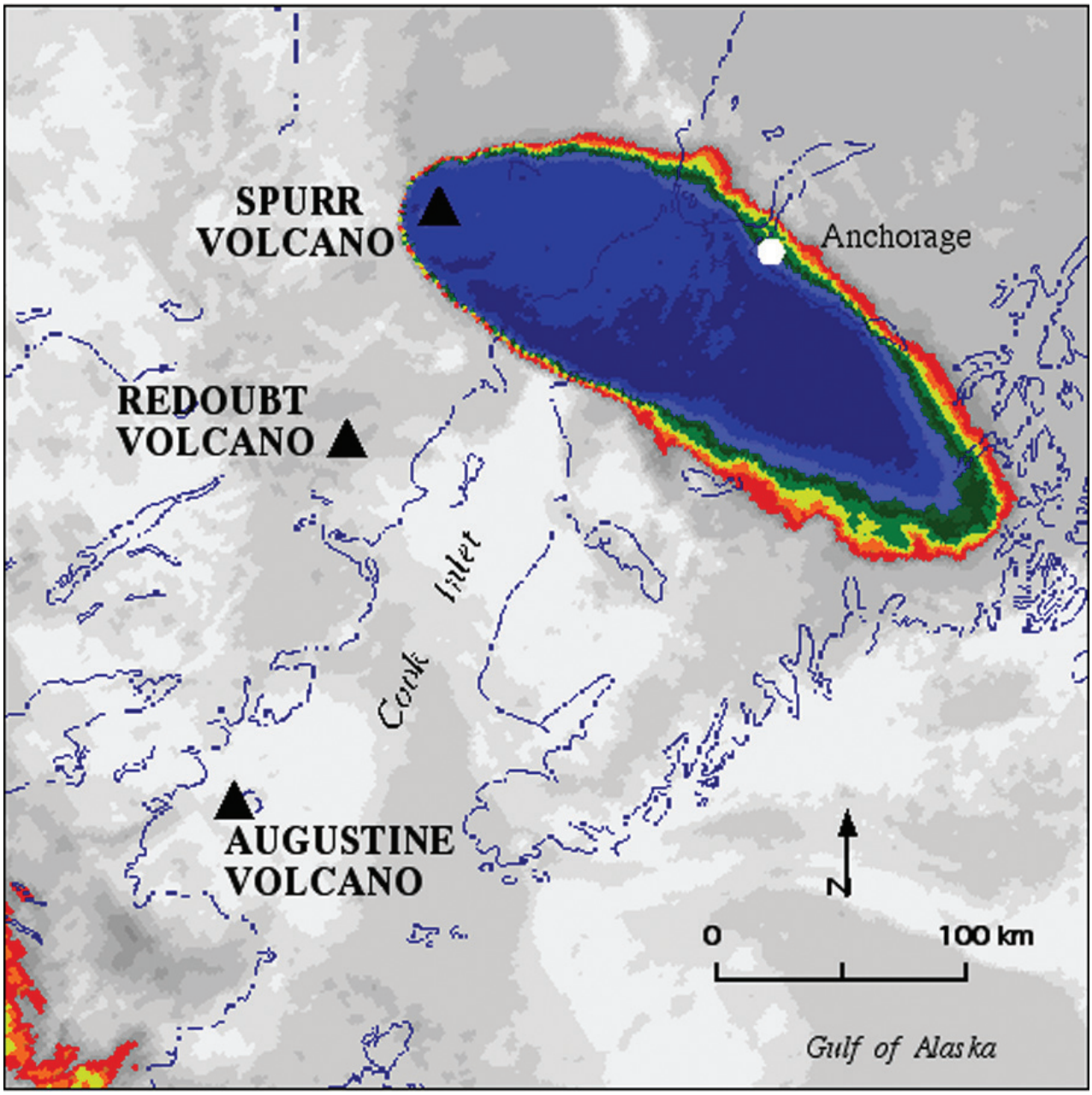

170 Minutes After Eruption

©2001, 2007 UAF Geophysical Institute

Ash Plume 3

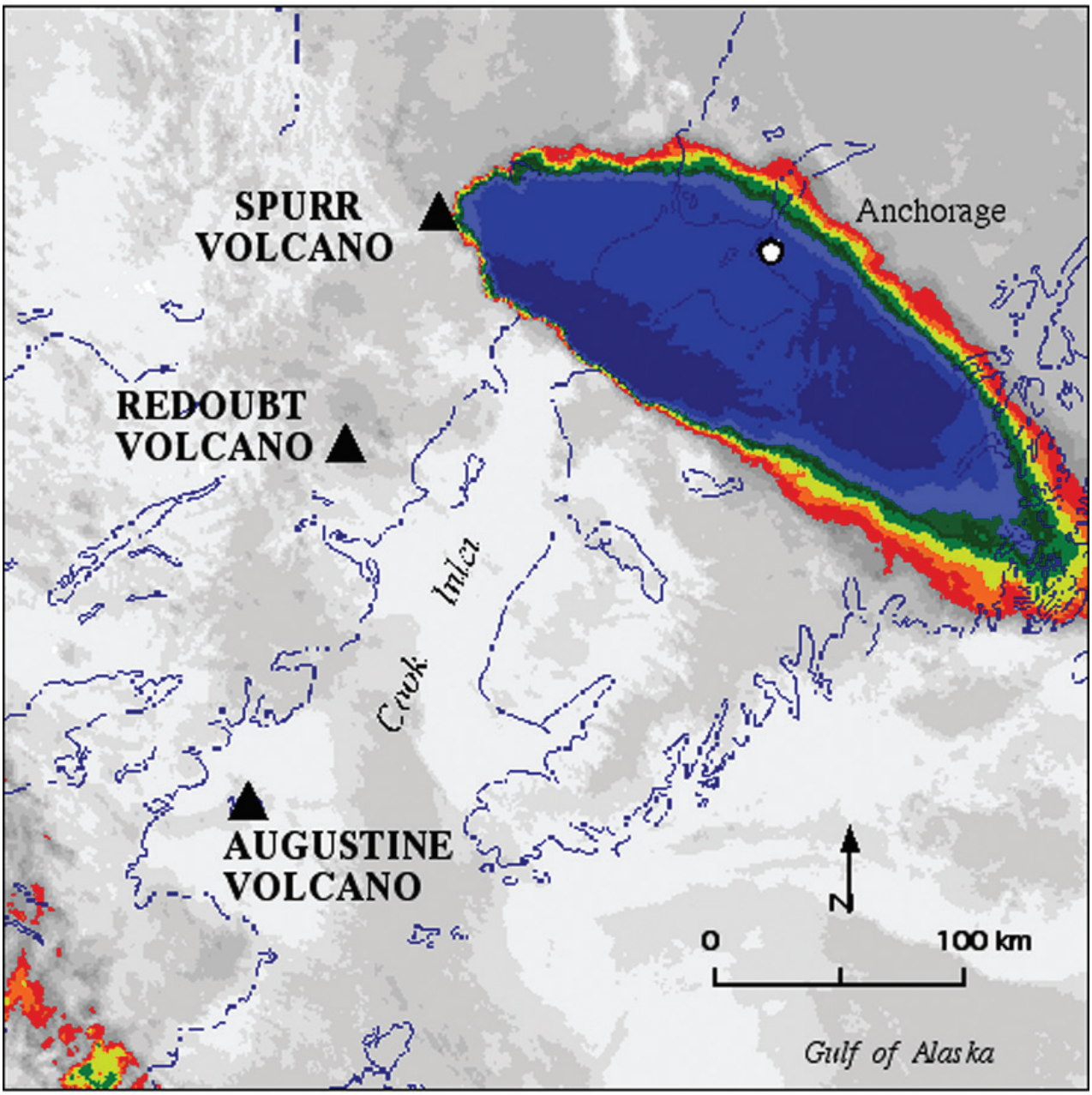

200 Minutes After Eruption

©2001, 2007 UAF Geophysical Institute

Ash Plume 4

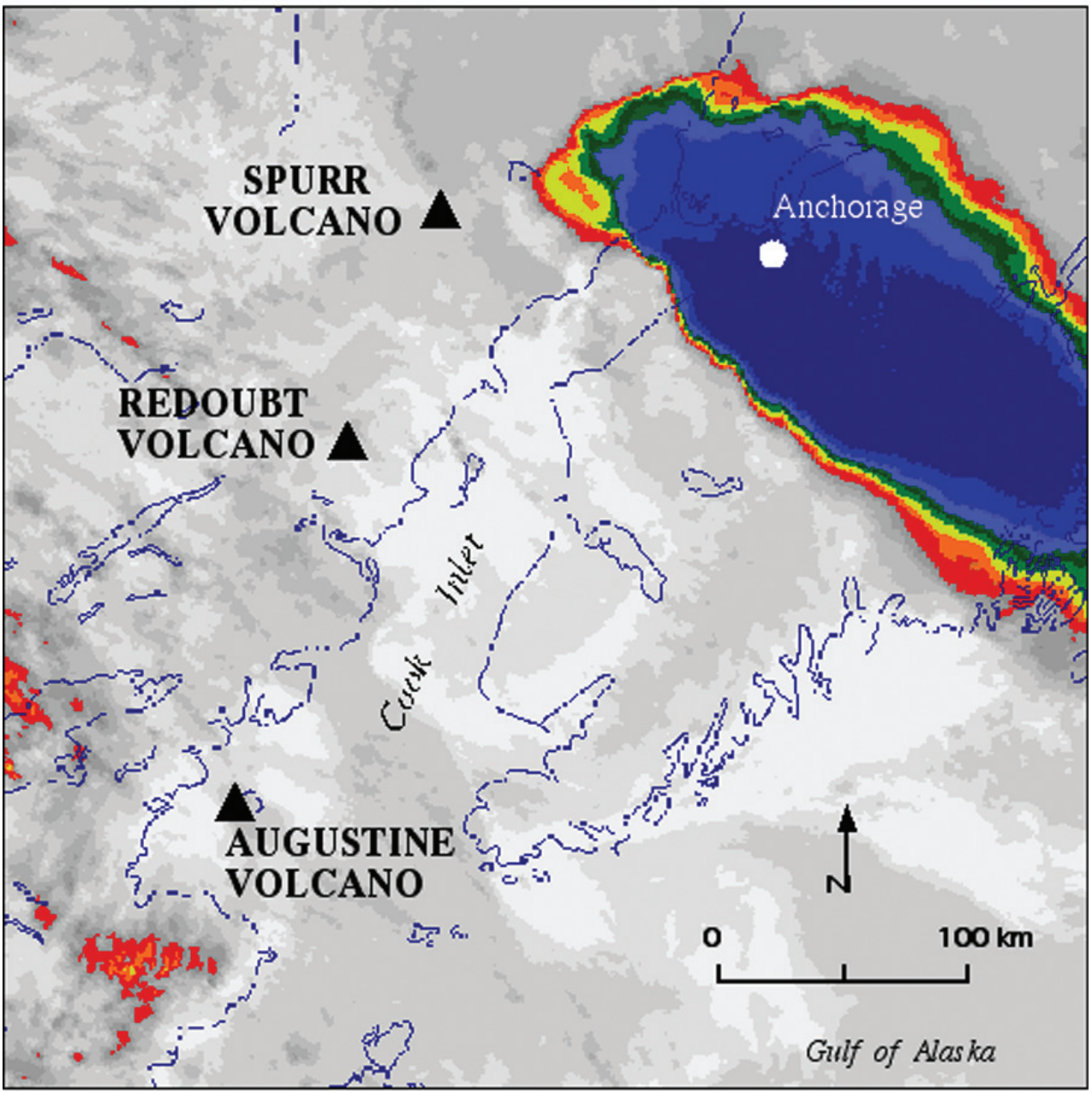

260 Minutes After Eruption

©2001, 2007 UAF Geophysical Institute